NAME _____ DATE _____

EXTENSION OF MATH DRAWINGS

Use math drawings to partition rectangle with square tiles, and relate to repeated addition.

1)

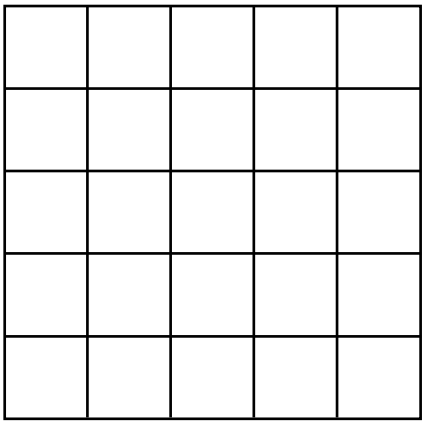

Draw 2 more rows and then 2 more column to make a new array.

Write a repeated addition sentence for the new array.

7 Rows of 7.

__ + __ + __ + __ + __ + __ + __ = ___.

2)

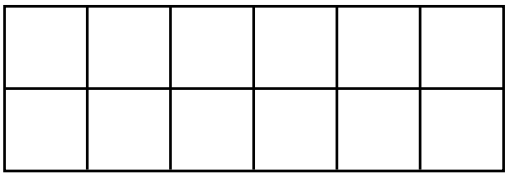

Draw a new array by 2 more rows and then 1 more column.

Write a repeated addition sentence for the new array.

4 rows of 7.

3)

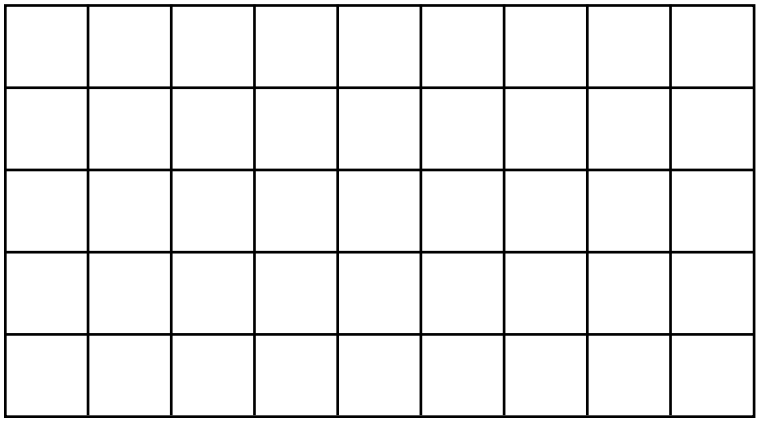

Draw 1 more row and then 1 more columns to make a new array.

Write a repeated addition sentence for the new array.

6 rows of 10.

___ + ___ + ___ + ___ + ___ + ___ = ___.

edubuzzkids.com © 2015. All Rights Reserved.